Prelab Questions

These questions need to be completed before entering the lab.
Please show all workings.

Marker's Initials

Prelab 1

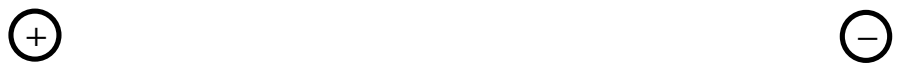

Sketch electric field lines and equipotential lines for the positive and negative point charges shown below. Treat these as separate point charges (not interacting).

Prelab 2

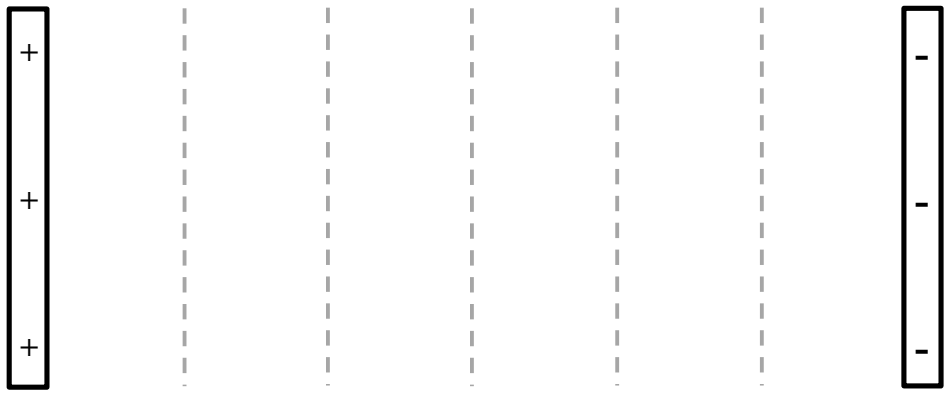

Sketch the electric field based on the configuration of the electric potential illustrated by the dashed lines below.

STAPLE YOUR PRE-LAB TO THIS PAGE

Name and Student Number: _____

Partner: _____

Date: _____

QUESTION 1:

CHECKPOINT:
Verify first equipotential is correct.

QUESTION 2:

QUESTION 3:

QUESTION 4:

QUESTION 5:

a)

b)

QUESTION 6:

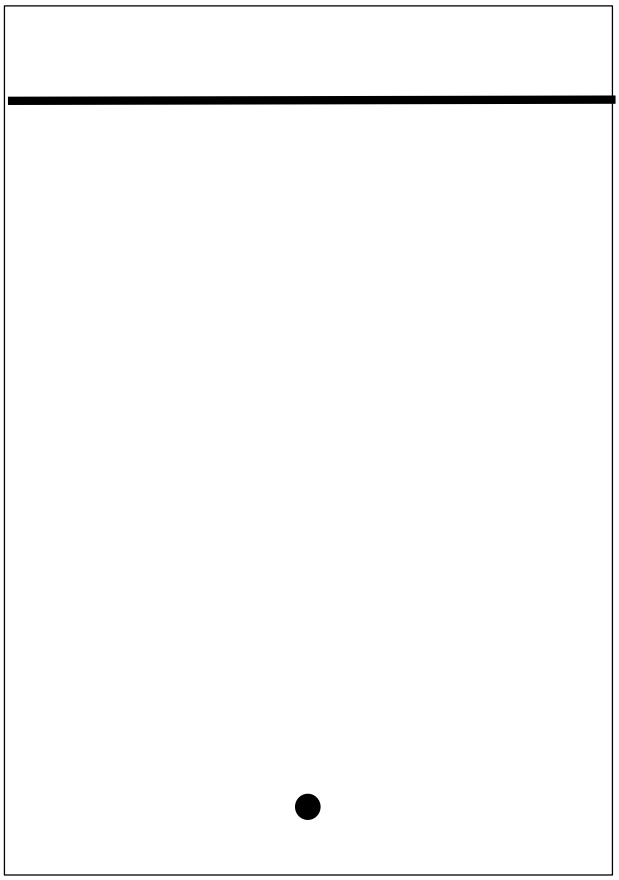

QUESTION 7: